TOMSK
POLYTECHNIC
UNIVERSITY

Case Study "Russian Agriculture"

1.

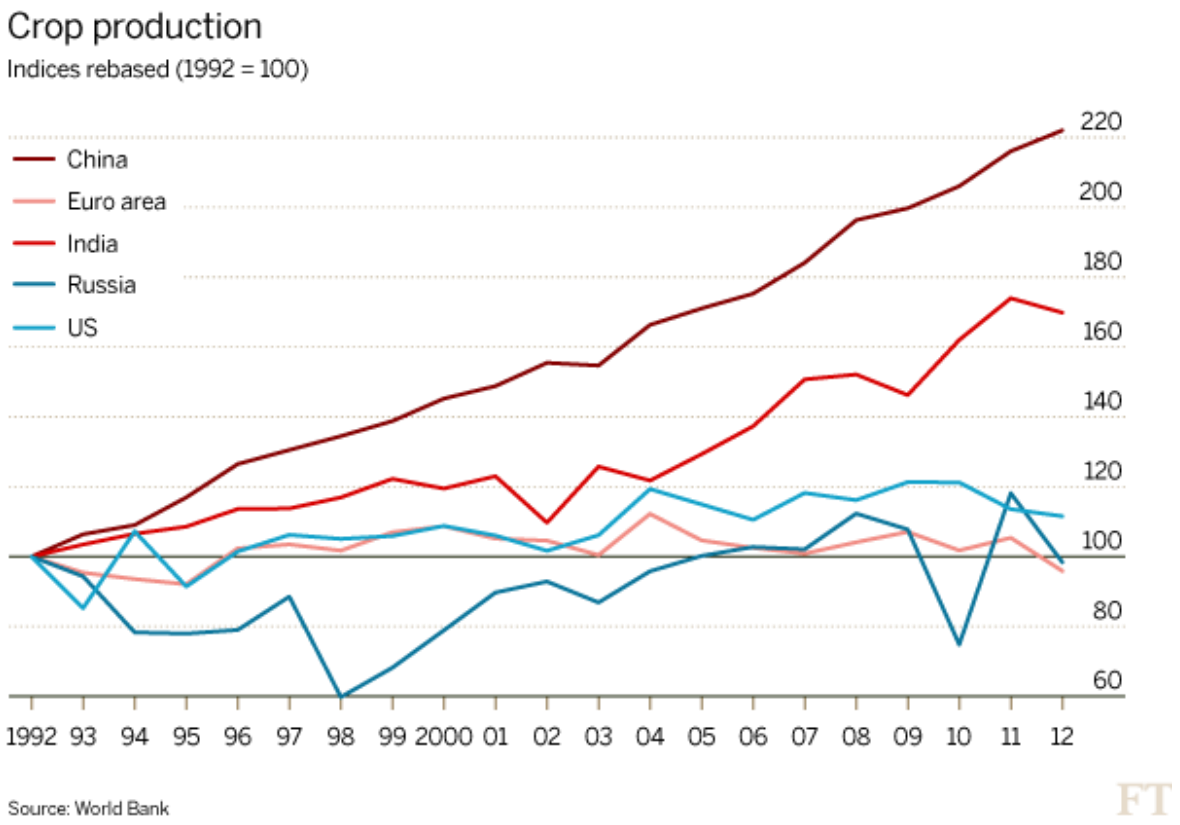

Review the information presented on the figures.
2. What conclusions can be made about Russian agriculture in 1998 and 2010, based on the first two graphs? Why the decline of agricultural production was in these years?
3. According to the figure 3, describe the livestock production in 1990s and 2000s.
4. Compare the 2, 4 and 5 figures. What trends can be seen from these data?

Land under cereal production

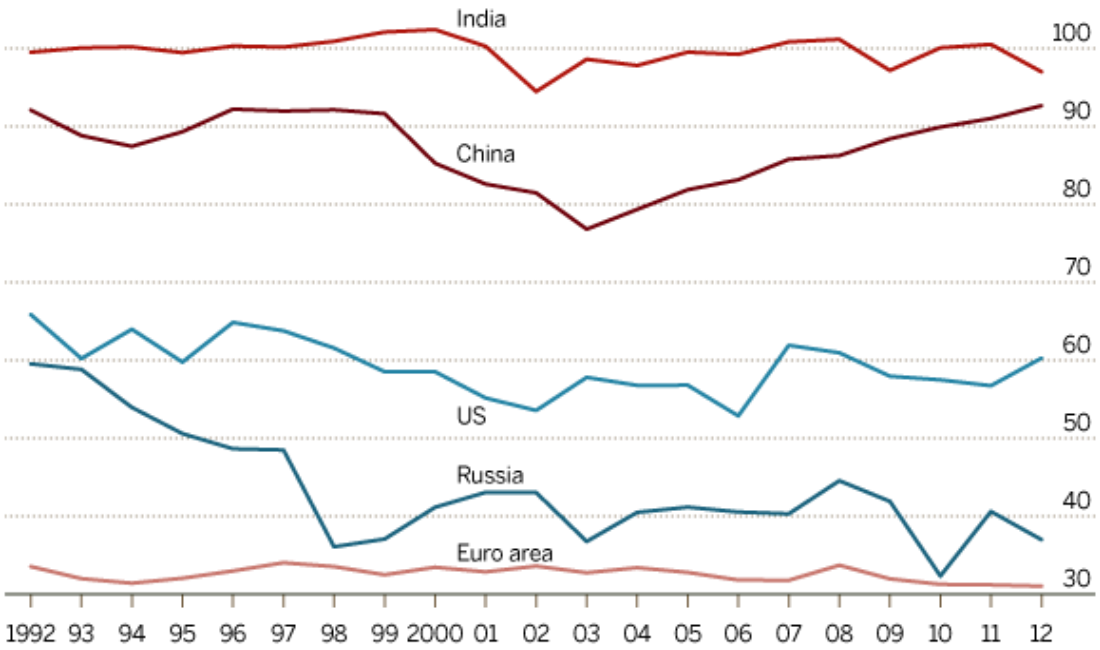

Hectares (m)

Source: World Bank

FT

Livestock production

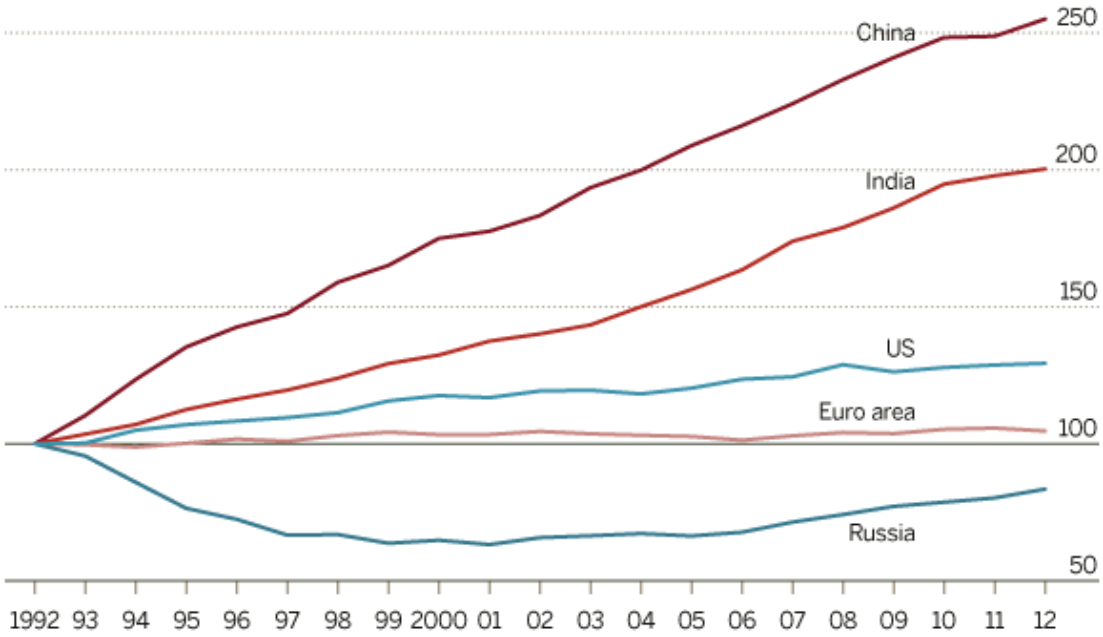

Indices rebased (1992 = 100)

Source: World Bank

FT

Russian rural population

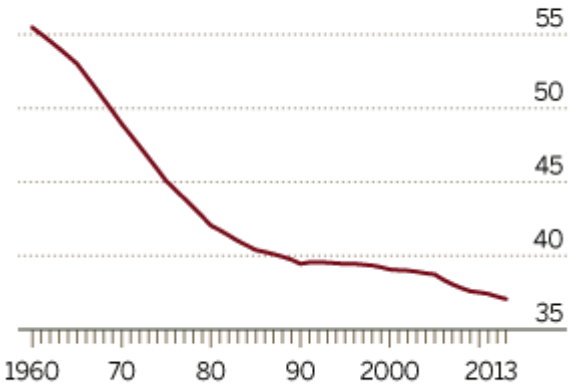

Millions

Source: World Bank

FT

Top 10 countries by arable land per capita

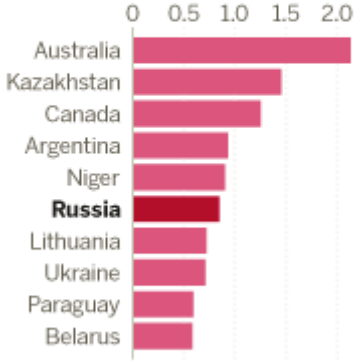

Hectares per person, 2011

Source: World Bank

FT